Bonus Activity

Find 3 countries that use a different type of money (currency) to Ireland.

Name the countries and draw some of the notes and coins that are used.

What coins are needed to make €1 in each purse.

Write or draw the answer in your Maths copy.

1

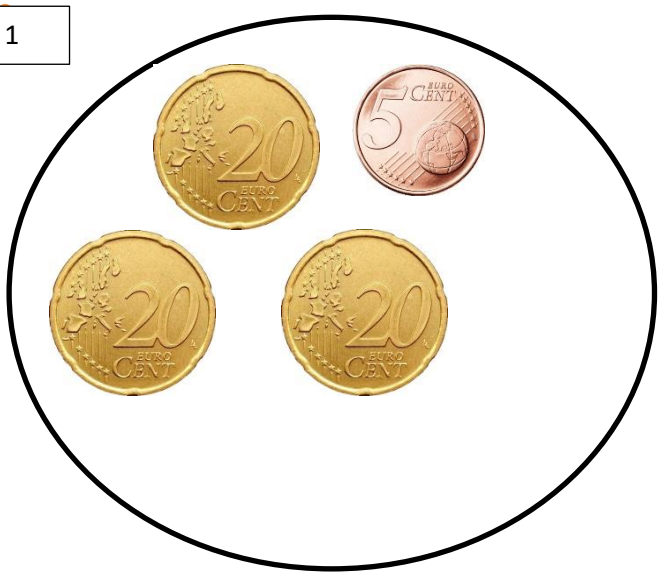

2

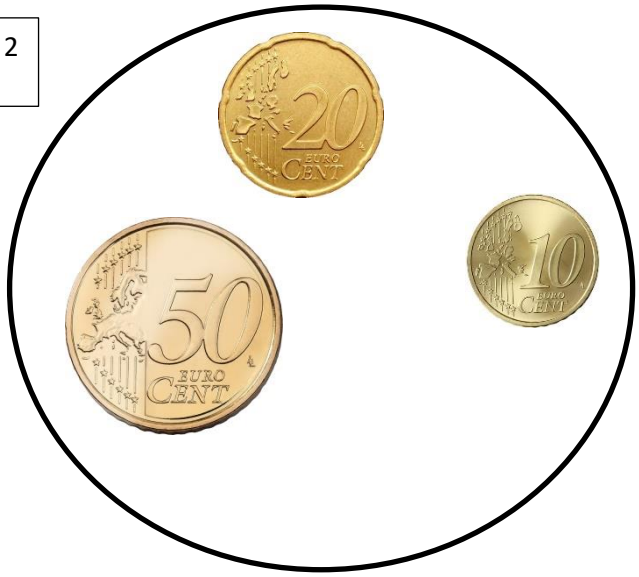

3

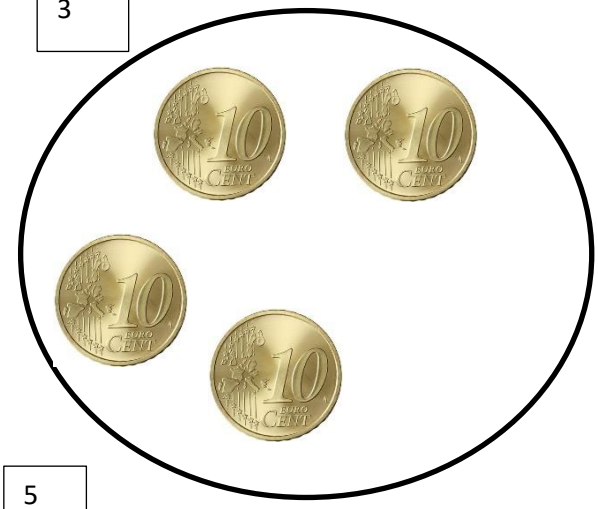

4

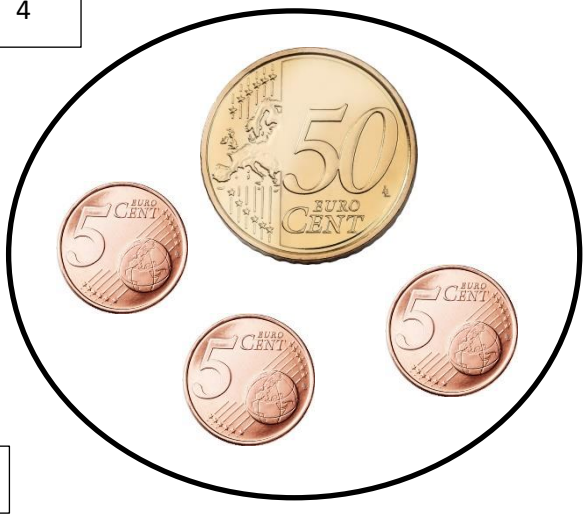

5

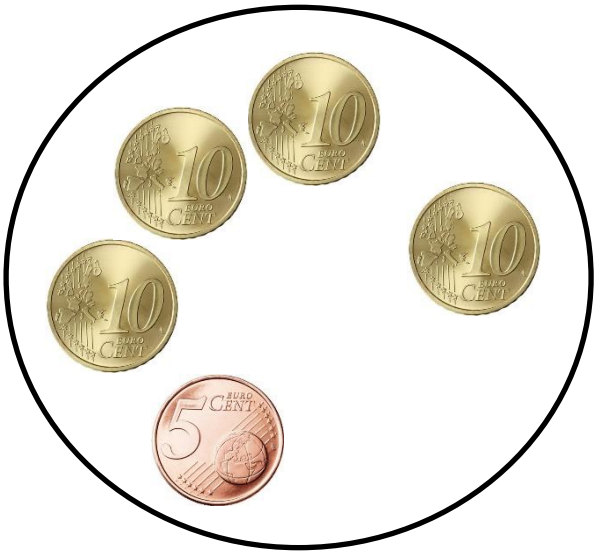

6

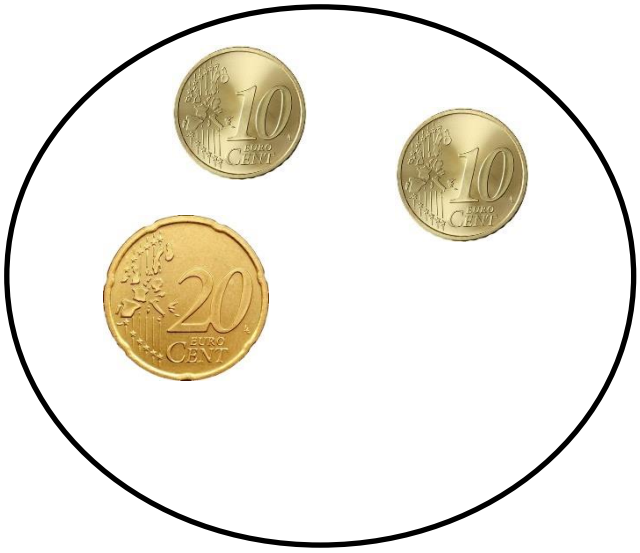

What coins are needed to make €2 in each purse.

Write or draw the answer in your Maths copy.

1

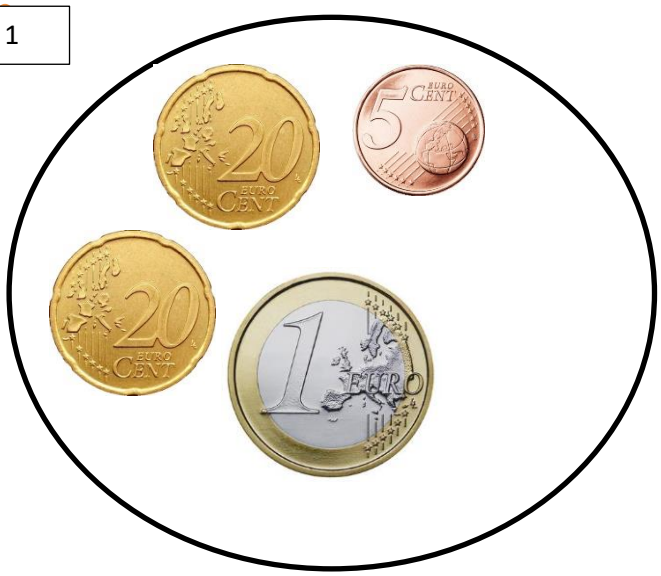

2

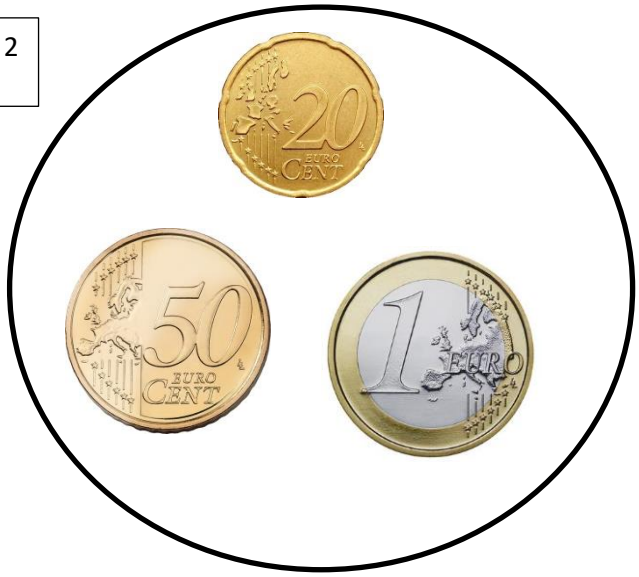

3

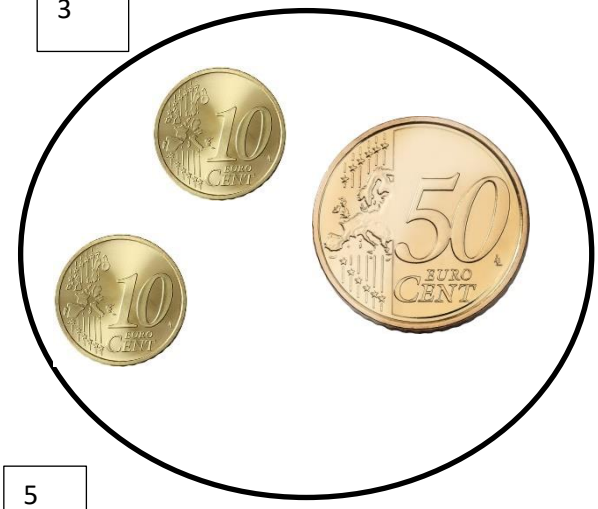

4

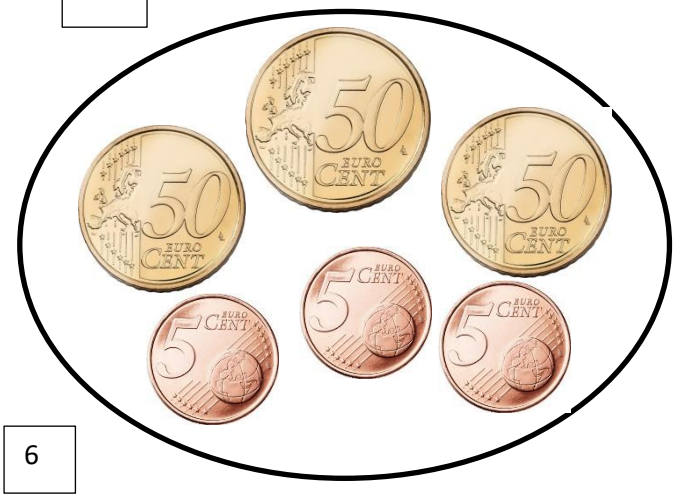

5

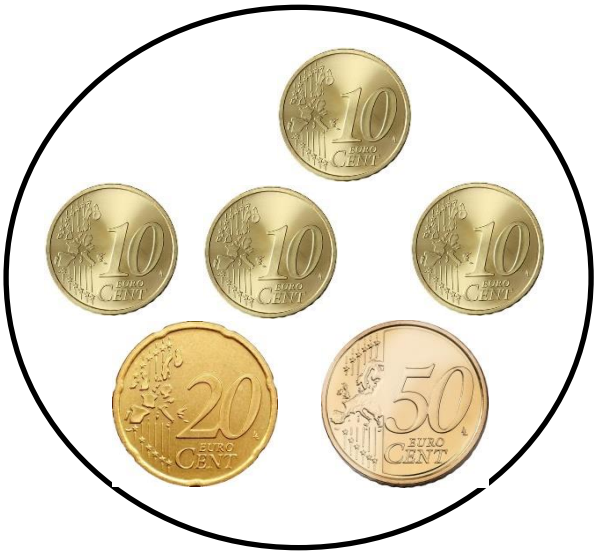

6

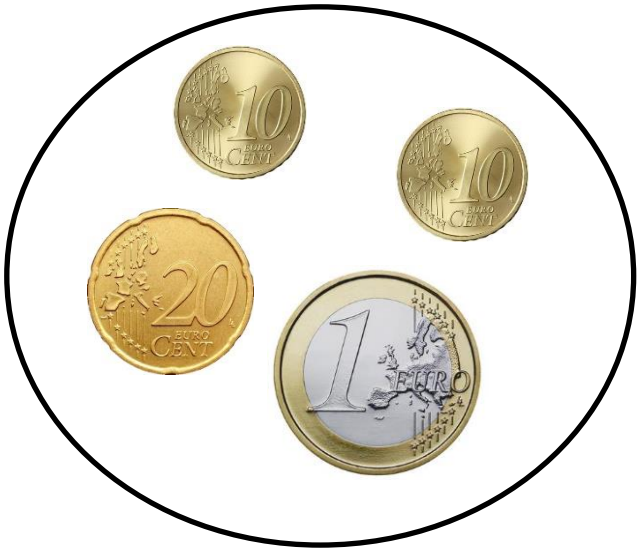

Persuasive Writing

Sample Plan Template

Money is the most important thing. Agree or disagree?